$y = ax^2$

年　組　名前

/ 6

■ 次の関数の表す放物線をかきなさい。

①

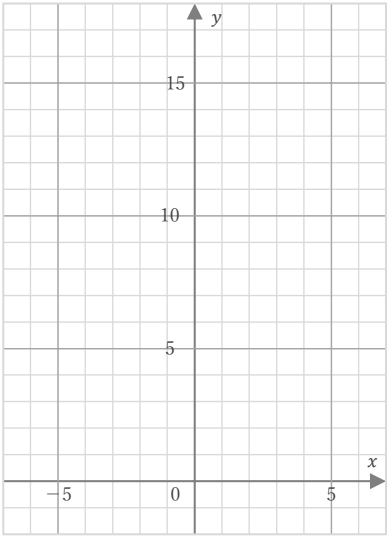

$y = x^2$

②

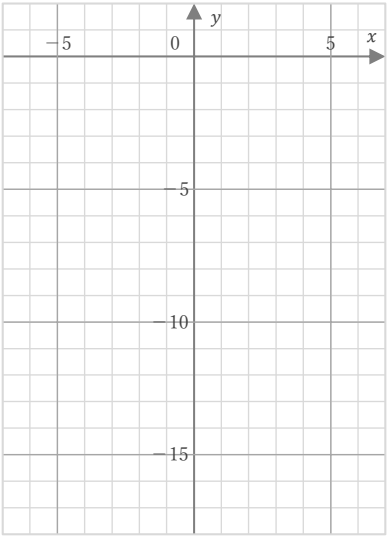

$y = -4x^2$

③

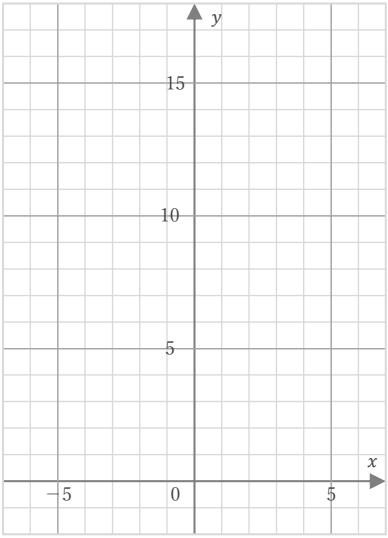

$y = \frac{1}{4}x^2$

④

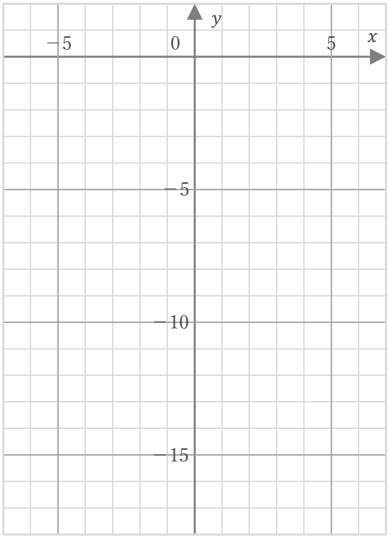

$y = -\frac{1}{3}x^2$

⑤

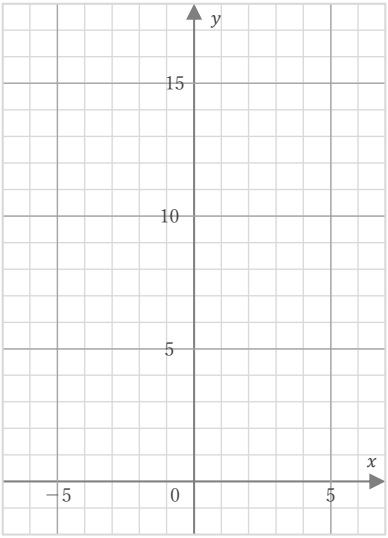

$y = 3x^2$

⑥

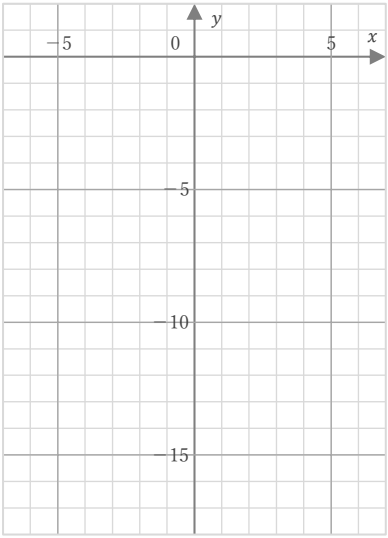

$y = -2x^2$

$y = ax^2$

年　組　名前

/ 6

■ 次の関数の表す放物線をかきなさい。

①

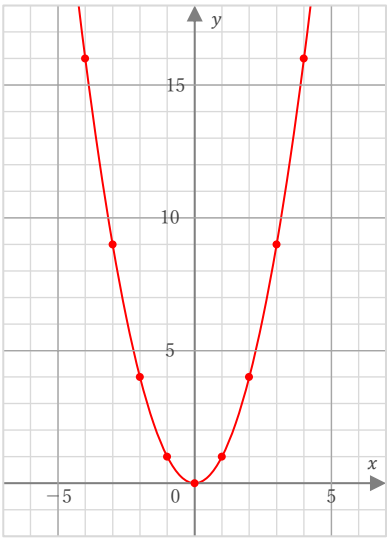

$y = x^2$

②

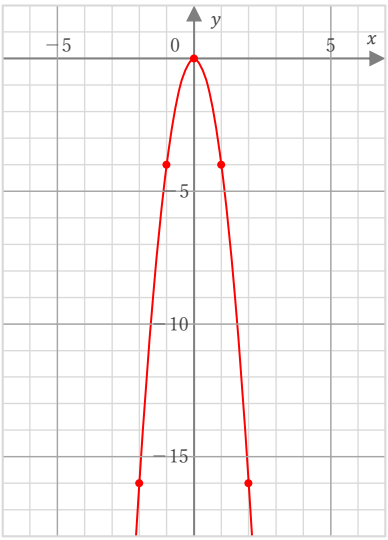

$y = -4x^2$

③

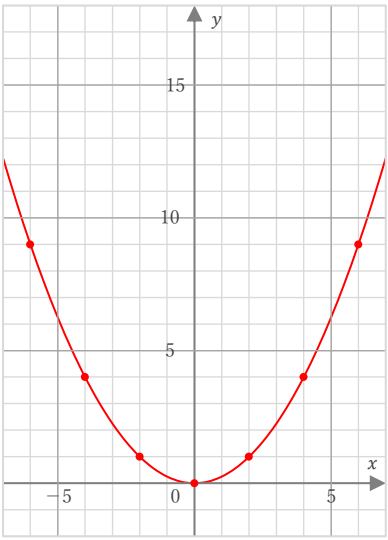

$y = \frac{1}{4}x^2$

④

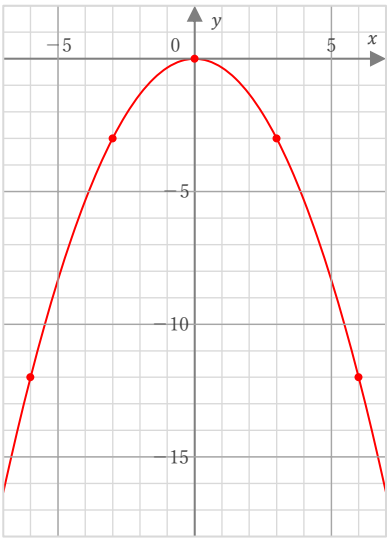

$y = -\frac{1}{3}x^2$

⑤

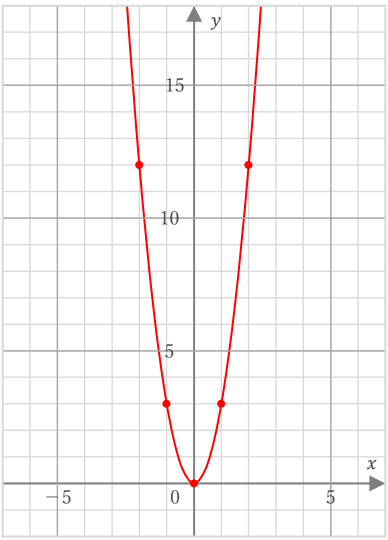

$y = 3x^2$

⑥

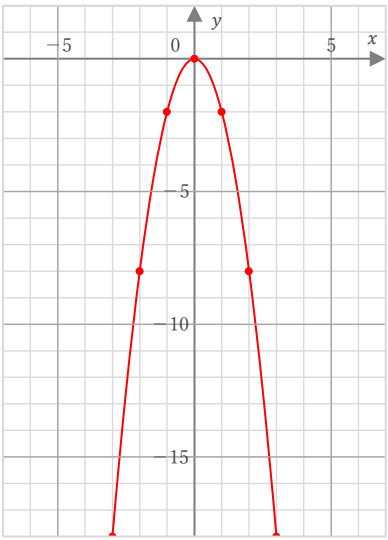

$y = -2x^2$